Chapter 10 Review/Test

Personal Math Trainer
Online Assessment and Intervention

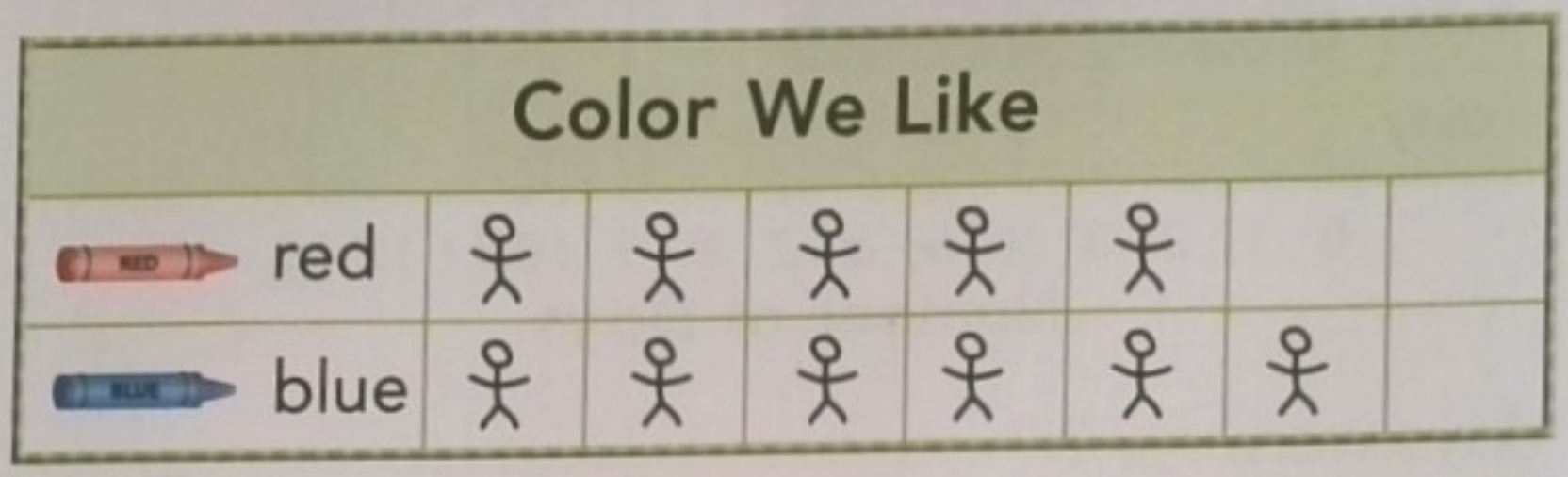

Use the picture graph to answer the questions.

Each 🧍 stands for 1 child.

1. How many children chose ?

☐

2. Is the sentence true? Choose Yes or No.

More children like blue than red. ○ Yes ○ No

5 children like red. ○ Yes ○ No

2 more children like blue than red. ○ Yes ○ No

3.

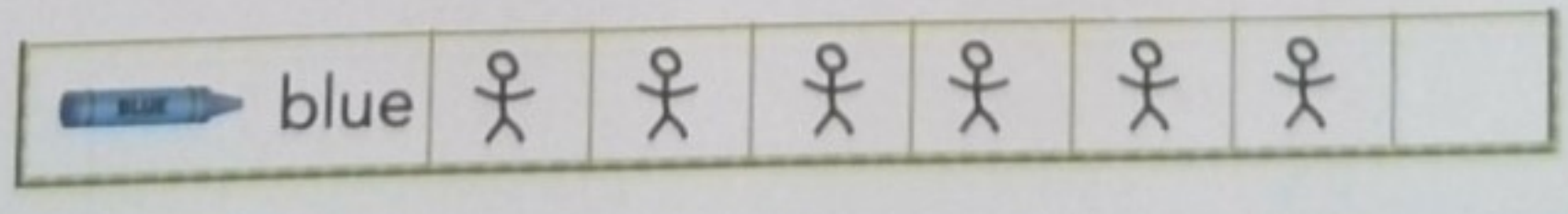

1 more child gets a . Draw what the blue row looks like now.

Houghton Mifflin Harcourt Publishing Company

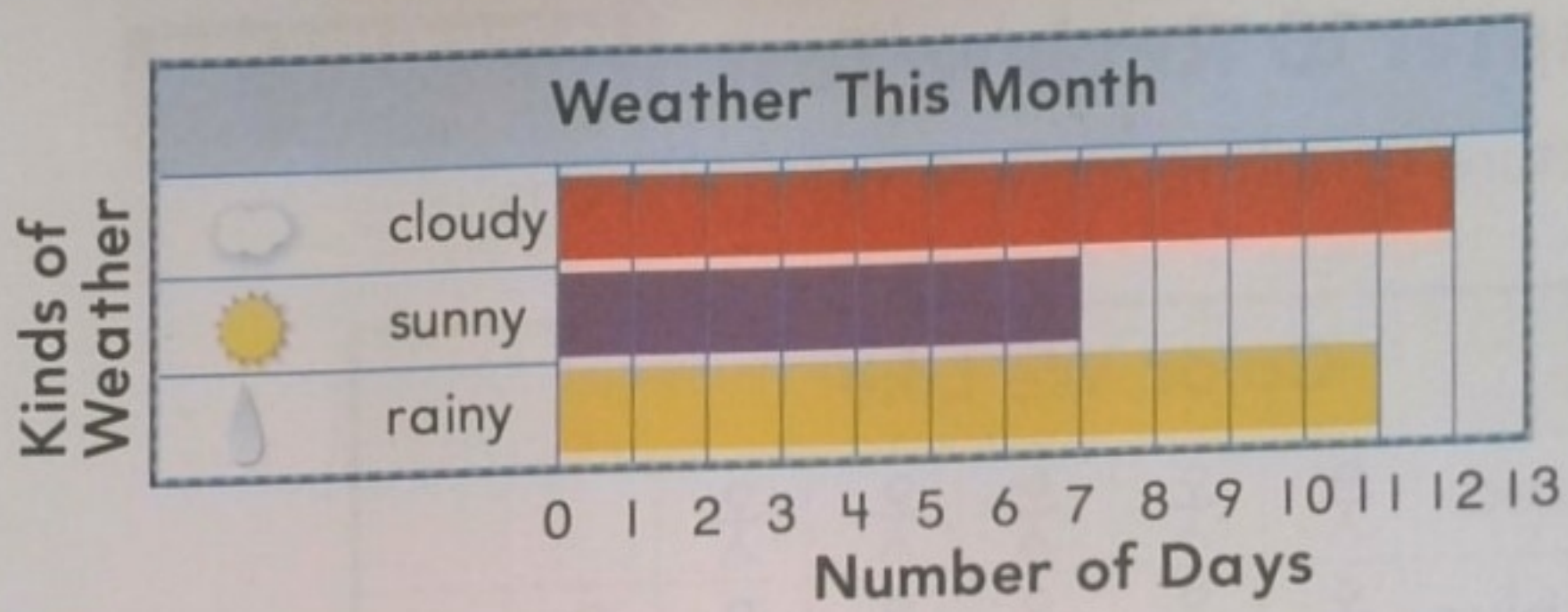

Use the bar graph to answer the questions.

4. How many days were ☀ ?

☐

5. Compare 💧 and ☀ days. Circle the number that makes the sentence true.

There were | 4 / 5 / 7 | more 💧 days than ☀ days.

6. Ann says the graph shows 1 more rainy day than cloudy days. Is she correct?

Choose Yes or No.

○ Yes ○ No

Explain your answer.

Harcourt Publishing Company

Use the tally chart to answer the questions.

Sam's Cars and Trucks		Total
cars		8
trucks	𝍸 I	6

7. How many 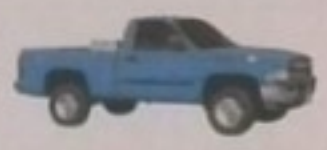 does Sam have?

8. Draw tally marks for the number of cars that the chart shows.

9. Circle the words that make the sentence true.

The number of tally marks for 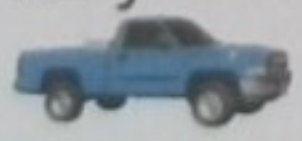 is

greater than
less than
equal to

the number of tally marks for 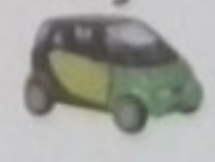 .

Company • Image Credits: (truck) ©Stuart Ke

10.

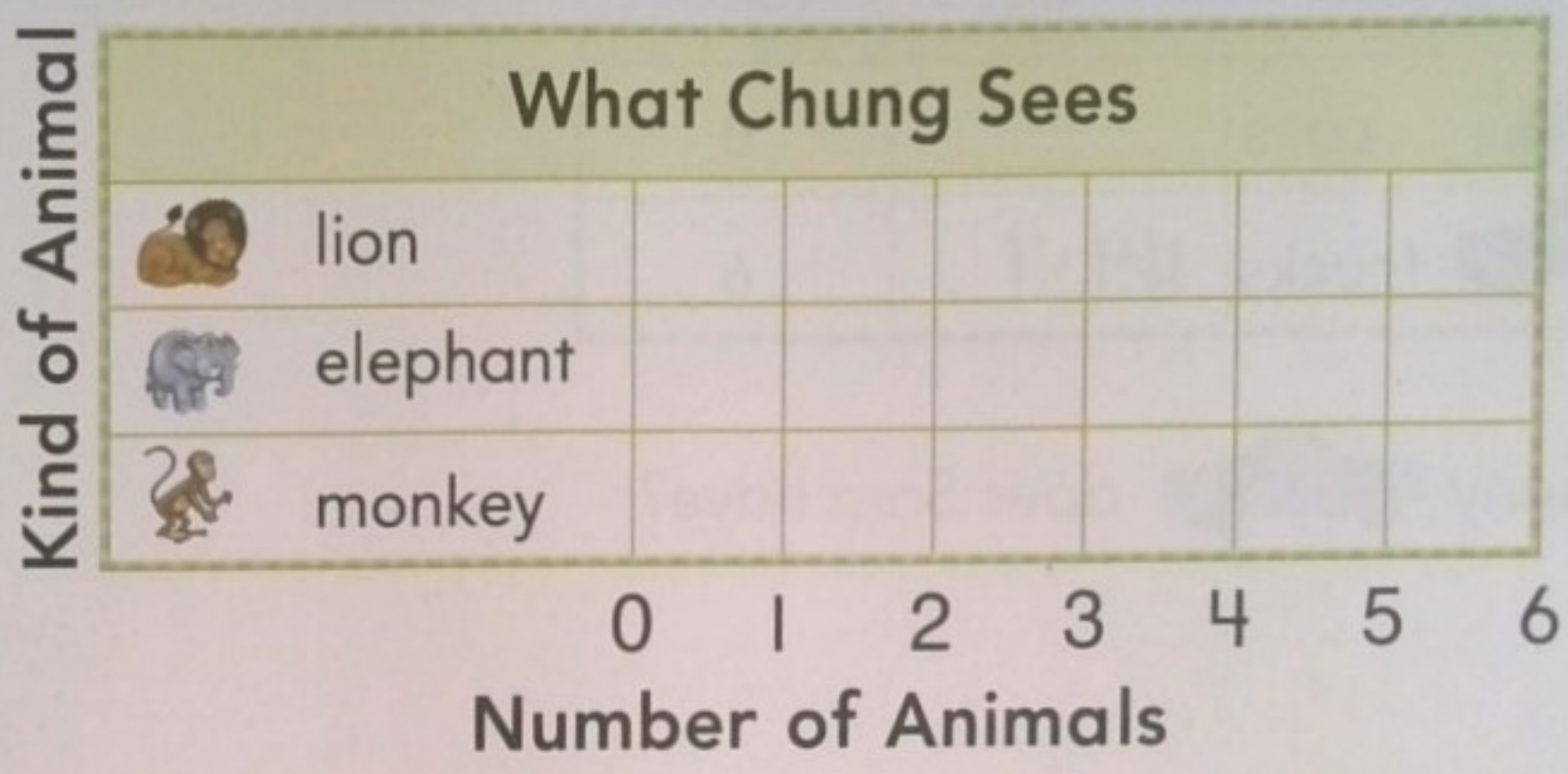

THINK SMARTER+ Chung visits the zoo.
He sees 2 . He sees 4 more than .
He sees 3 fewer than . Make a bar graph.

Use the bar graph to answer the question.

11. GO DEEPER How many more does Chung see than and altogether?

_____ more

12. Write another question that can be answered by the bar graph.

Houghton Mifflin Harcourt Publishing Company